Thakur Educational Trust's (Regd.)

THAKUR VIDYA MANDIR HIGH SCHOOL & JUNIOR COLLEGE

III Terminal Examination 2015-16

Subject : English

Std: III **MARKS: 80**

DATE - 04/04/2016 **Time : 2.45 hrs**

QIA] Fill in the blanks : **(6)**

1. The rooks are flying to their _____.
2. Polynesia was a _____.
3. The _____ of a robot can be compared to the eyes, ears, nose etc. of a human being.
4. An _____ is a mountain top that rises out of the ocean water.
5. Gadge Baba always carried a _____ and a stick.
6. _____ is the yellow powdery stuff on flowers.

B] Match the columns : **(6)**

A	B
1. robot	a) unable to stay still or quiet
2. parrot	b) lives in sea
3. restless	c) weapon of the bee
4. wood	d) works on orders
5. blue whale	e) a small forest
6. sting	f) two languages

C] State whether the following statements are true or false: **(6)**

1. Robots are capable of thinking.
2. Pinocchio found Geppetto in the shark's stomach.
3. There aren't any plants in the sea.
4. Jimmu was a very ungrateful person.
5. Deep down in the ocean, there is no sunlight.
6. A human being never gets tired.

D] Complete the following sentences : **(2)**

1. Thousands of people flocked to _____
2. After two days of not doing any work, the eyes could not _____

QII A] Write any two rhyming words for the following : **(5)**

1. bright
2. look
3. bed
4. wrong
5. weak

B] Write the opposites for the following : **(5)**

1. complex x
2. possible x
3. deep x
4. rough x
5. give x

C] Add 'ness' or 'ment' to the following words to make new words : (3)

1. silly
2. pay
3. weak

D] Add ' ly ' to the following words : (2)

1. proud
2. slow

E] Make sensible words by rearranging the letters given below : (3)

1. piorswh
2. raetche
3. rowlfe

F] Frame a sentence of your own with the help of the following words : (2)

1. lovingly
2. audience

QIII A] Answer in one word : (5)

1) Which part of the body digests the food ?
2) What colour is the cherry tree in the poem 'Baby's Dress' ?
3) What is a very big sea called ?
4) What time of the day is mentioned in the poem 'Bedtime' ?
5) What did the kettle turn into when put on fire ?

B] Who said to whom ? (2)

1) " That's a good idea! "
2) " You silly fellow! "

C] Punctuate the following : (2)

1) i went with my brother my sister and my mother for a walk
2) whenever he put the tools to the block to cut it to carve it or to scrape it it began to talk

D] Answer the following in one sentence each : (5)

1) What was Gadge Baba's way of serving God ?
2) What did the puppet Pinocchio want ?
3) What is an ocean floor ?
4) List the mechanical parts of a robot.
5) Why does the teacher not feel like missing school ?

E] Answer the following questions briefly : (6)

1) Wherever he went, what did Gadge Baba do ?
2) How did Pinocchio become a real boy at the end ?
3) Why was the old man proud of his house ? Describe his house.

Grammar

QIV A] Do as directed : (13)

1. I _____ (write) a letter to my grandfather.
   [Fill in the blank using the simple past tense form of the word given in the bracket]
2. The bus fell _____ the river.
   [Fill in the blank with the correct preposition]
3. Sheela has a beautiful doll.
   [Underline the subject and circle the predicate]
4. Anjali is my sister. <u>Anjali</u> is good at sports.
   [Rewrite the sentence using pronoun in place of the underlined word]

5. I am called man's best friend. I am a _____.
   [Fill in the blank with the correct name of the animal]
6. Chocolates do like you
   [Rewrite the sentence correctly using proper punctuation]
7. Write the plural form of the given nouns:
   i) story ii) calf
8. The sun rises _____.
   [Complete the sentence using correct phrase]
9. He ate quickly. He was very hungry.
   [Rewrite the sentence using a suitable conjuction]
10. crack, crush, crate, crow
    [Take away the first letter of each word in the group to get new words]
11. i) as _____ as ice ii) as wise as an _____
    [Fill in the blanks with the correct comparison]
12. I pull Santa's sleigh. I am a _____
    [Fill in the blank with the correct name of the animal]

B] Read the passage and answer the questions given below : (3)

Noddy, the bear went for a holiday by the sea. He was a very good swimmer. He swam in the sea all day. When he got tired he rested under a plam tree.

Questions:

1) Where did Noddy go for a holiday?
2) Where did he rest when he got tired?
3) Write the opposites for
   i) good ii) under

C] Write an essay on the following topic : (4)

The festival of Holi.

All the best

ठाकुर विद्या मंदिर हायस्कूल एण्ड ज्युनियर कॉलेज
तृतीय सत्र परीक्षा – 2015–16

नाम _____ वर्ग _____ कमांक _____

विषय – हिन्दी अंक – 30

दिनांक : 09.04.2016 कक्षा – तीसरी समय : 1 घंटा 30 मिनट

प्र. 1. रिक्त स्थानो में उचित अक्षर लिखिए: ;थ्पसस पद जीम इसंदो with the correct letter) 4

1) ट् + _____ = टौ 2) _____ + ए = ने

3) प् + अं = _____

प्र. 2. जोडियॉ मिलाओ: (Match the column) 3

1) 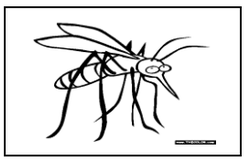

2) 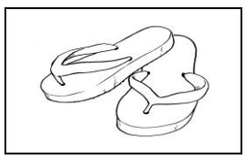

3) 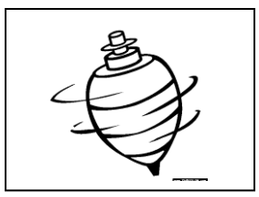

अ) चप्पल

ब) लट्टू

स) मच्छर

प्र. 3. संयुक्ताक्षर लिखिए : (Join the letters & write) 4

अ) भ् + य = _____ ब) स् + व = _____

स) ह् + म = _____ द) ग् + ग = _____

प्र. 4. अक्षरों को जोडकर शब्द बनाइए: (Join the letters & make a word) 4

1) प + ै + स + ा = _____

2) त + ् + ण = _____

3) ट् + र + क = _____

4) इ + ॅ + ज + न = _____

प्र. 5. किन्ही पाँच रंगो के नाम हिन्दी में लिखिए : 5
(Write the names of any five colours in Hindi)

1) _____ 2) _____ 3) _____

4) _____ 5) _____

प्र. 6. किन्ही पाँच जंगली जानवरों के नाम हिन्दी में लिखिए : 5

(Write the names of any five wild animals in Hindi)

1) _____ 2) _____ 3) _____

4) _____ 5) _____

प्र. 7. नीचे दिए गए अंग्रेजी अंको को हिंन्दी अंको और शब्दों में लिखिए । 6

(Write following English numbers in Hindi numbers & words)

English numbers	Hindi numbers	Hindi words
अ) 8	_____	_____
ब) 12	_____	_____
स) 29	_____	_____

शुभकामनाएँ

Thakur Educational Trust's (Regd.)

THAKUR VIDYA MANDIR HIGH SCHOOL & JUNIOR COLLEGE

III Terminal Examination 2015-16

Subject : Maths

Std: III **MARKS: 90**

DATE - 07 /04 /2016 **Time : 2 hrs 45 mins**

QI A] Fill in the blanks: **6**

1. A quarter part of 16 is _____
2. 20 x 20 = _____.
3. 4 H 3T = _____ T.
4. In a leap year, February has _____ days.
5. One dozen mangoes means _____ mangoes.
6. 6 T + 3 T = _____.

B] Match the following: **6**

		B
1)	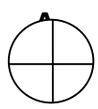	a) 30 minutes
2)	3U + 2U + 1U	b) 2 T 7 U
3)	Half an hour	c) 900 + 90 + 8
4)	7 H – 5 H	d) Three quarters
5)	27	e) 6 U
6)	998	f) 2 H

C] Colour the given fractions : **6**

1) A half

2) A quarter

3) Three – quarters

QII Do as directed :

1) a] 43 X 14 c) 53 X 7 (Solve by using lattice method) **4**

2) __ 4. 5) 27 (05 (Write the Dividend, Divisior, Quotient and Remainder beside the arrows) **2**

0

27

25

02

3) a) 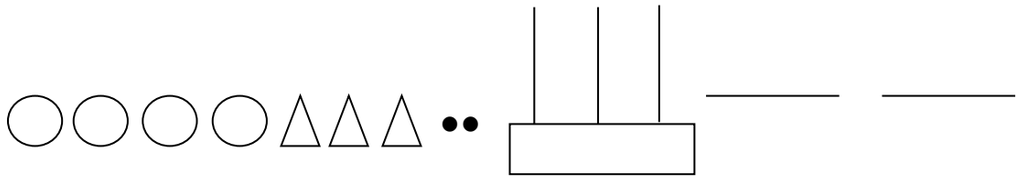 **4**

b) 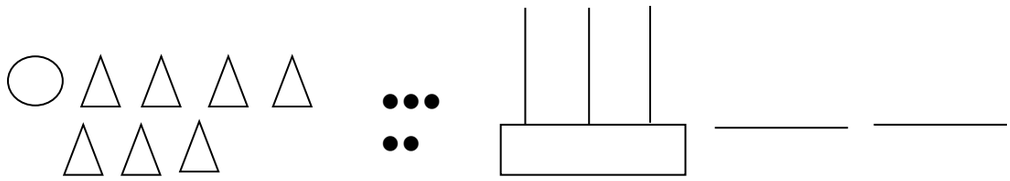

(Place the right number of beads on the wire of the abacus. Write the number in figures and in words)

4) There are 12 apples. It has to shared equally among the children. How many apples did each child get? (Complete the given table) **2**

Total apples	Soham	Riya	Priya	Raju
12				

5) a) 4 2

b) 3 6 (Multiply) **4**

X 2 x 3

_____ _____

_____ _____

6) Write the smallest and biggest three-digit number using the given digits **4**

a) 4, 6, 8 b) 6, 0, 3

QIII A] Add : **8**

1) 349 + 219 2) 382 + 199

3) 370 + 105 4) 246 + 122

B] Divide : **8**

1) 18 ÷ 3 2) 29 ÷ 7

3) 49 ÷ 8 4) 36 ÷ 6

C] Subtract : **8**

1) 567 – 249 2) 680 – 154

3) 800 – 207 4) 752 – 247

QIV A] Complete the given table and answer the following questions : **10**

1) About how many children does the table inform us?
2) How many children took a walk in the garden?
3) What did the least number of children do?
4) How many children played games?
5) What did the most number of children do?

B] Observe the given calendar and answer the following questions: **6**

1) How many Sundays are there in this month?
2) Which day occurs five times?
3) What is the date on the third Saturday?
4) On what dates does Monday come?
5) What day is it on 29th ?
6) Which festivals are celebrated in this month?

QV Solve the following word problems : **12**

1) One litre of milk costs ₹ 45. How much will be the cost of 8 litres of milk?
2) Ajit had 226 blue marbles and Sagar has 448 red marbles. How many marbles do they have altogether ?
3) There are 375 girls 215 boys in a school. How many more girls are there than boys ?
4) Raju had Rs. 550. He spent ₹ 375 for buying books. How many rupees is left with him?

All the best

ठाकुर विद्यामंदिर हायस्कूल एण्ड ज्युनिअर कॉलेज

विषय–मराठी | तृतीय सत्र परीक्षा–**2015 .2016** | गुण – **30**

दिनांक – **02.04.2016** | इयत्ता – तिसरी | वेळ – **2**तास **45** मि.

नाव : _____ तुकडी : _____ पटकमांक : _____

प्र. 1ला. रिकाम्या जागी योग्य स्वर लिहा. (Fill in the blanks with correct swar) **2**

अ आ ___ ई उ ऊ ऋ ___ ऐ ओ ___ अं ___

प्र. 2रा. रिकाम्या जागी योग्य व्यंजन लिहा. (Fill in the blanks with the correct vyanjan) **2**

च ___ ___ ___ ___

प्र. 3रा. रिकाम्या जागी योग्य अक्षर लिहा. (Fill in the blanks with the correct letter) **3**

1) ख् + ___ = खो

2) ट् + ऐ = ___

3) ___ + ऊ = तू

4) थ् + ___ = था

5) स् + अं = ___

6) ___ + औ = मौ

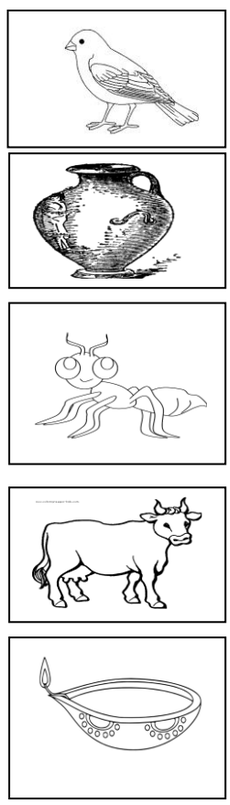

प्र. 4 था. चित्र व शब्दांच्या योग्य जोडया जुळवा. **5**

(Match the picture with their proper words)

'अ' गट **'ब' गट**

1) गाय

2) पक्षी

3) दिवा

4) माठ

5) मुंगी

प्र.5वा. अ) खालील मराठी शब्दांचे अर्थ इंग्रजीत लिहा. **3**

(Write the meaning of the following word in English)

1) चमचा - _____

2) अंग - _____

3) सुंदर – _____

ब) खालील इंग्रजी शब्दांचे अर्थ मराठीत लिहा. **3**
(Write the meaning of the following word in Marathi)

1) wall - _____
2) mango - _____
3) garden - _____

प्र. **6**वा.अ) खालील अक्षरापासून योग्य शब्द बनवा. **2**
(Form the correct word from the following letter)

1) क ड मा = _____
2) स ई म = _____
3) न मा = _____
4) ल ण सू = _____

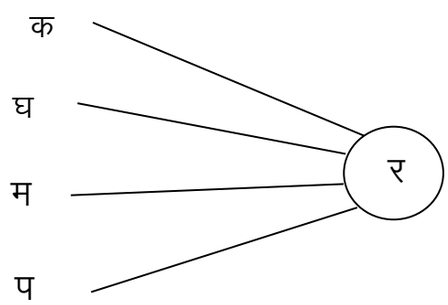

ब गोलातील अक्षर जोडून शब्द बनवा. **2**
(From the correct word by joining the letter given in the circle)

1) _____
2) _____
3) _____
4) _____

प्र. **7**वा.अ) खालील मराठी अंक मराठी शब्दांत लिहा. (Write the number names in Marathi) **2**

1) 17 – _____
2) 30 – _____

ब कोण ते लिहा. (Name the following) **2**

1) गरगर फिरणारी – _____
2) सुंदर – _____

प्र. **8** वा. खालील प्रश्नांची एका शब्दात उत्तरे लिहा. (Answer in one word) **4**

1) पाण्याच्या हौदात काय होते ? _____
2) मुलांचा दिवस कसा गेला ? _____
3) झाडाजवळ काय आहे ? _____
4) गाईचे दूध कोणी काढले ? _____

हार्दिक शुभेच्छा

Thakur Educational Trust's (Regd.)

THAKUR VIDYA MANDIR HIGH SCHOOL & JUNIOR COLLEGE

III Terminal Examination 2015-16

Subject : E.V.S

Std: III **MARKS: 80**

DATE _ 1/ 4 /16 **Time : 2.45 hrs**

QI A Fill in the blanks: **10**

1. _____ is the festival that marks the end of winter.
2. _____ develops from flower.
3. _____ start falling at the age of 7 or 8 .
4. No two persons are exactly _____.
5. _____ is available plenty in the sea.
6. _____ water has no colour, smell or taste.
7. In a community , we get _____.
8. There are _____ main directions.
9. A baby is given _____ to prevent diseases.
10. In the _____ season, the climate is cool and pleasant.

B] Match the pairs : **6**

A	B
1. India	a) Kerala
2. Owl	b) helping each other
3. Summer	c) Nation
4. Rules	d) nocturnal animal
5. Co- operation	e) are same for everybody
6. Onam	f) February to May

C] State true or false : **6**

1. We can climb stairs with the help of our legs.
2. Yogurt and buttermilk are not good for our health .
3. Water is transparent.
4. The west lies opposite to south.
5. The moon cannot be seen on the day of the new moon .
6. Small babies should not be carried .

D) Write the missing links : **4**

1. Cane : Weaving : _____
2. _____: Fruit processing : Jam / Jelly
3. Cotton : _____ : Textile
4. Iron : Automobile industry : _____

Q II A Name the following : **8**

1. Name of your district.
2. One ruminating animal.
3. Season that sets with thunder and lightning.
4. Part of the body that joins the head and torso.
5. Place where ice is made on a large scale.
6. Season in which we get mango pulp.
7. One festival related to agriculture.
8. Capital of India.

B. Find the odd man out : - **5**

1. cycling, playing kho- kho, reading a book, dancing.
2. upper arm, nose, fore arm, wrist.
3. Ice, steam, water, oil.

4. Holi, Baisakhi, Bailpola, Christmas.
5. Watcing T.V, playing chess, sweeping floor, drawing picture.

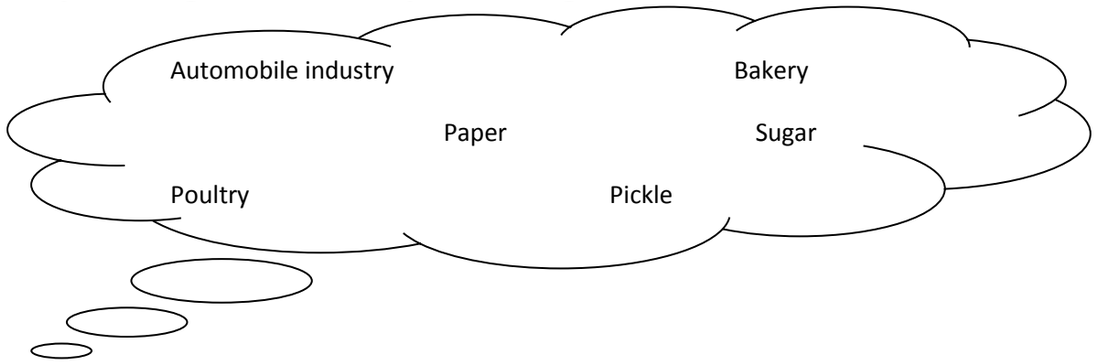

C. Classify into large scale industry and cottage industry. **3**

D. Answer in one sentence: **10**

1. What do ants walking in a queue imply?
2. When does a plant begin to flower?
3. What are the phases of the moon?
4. With whom do we live at home?
5. Which is the best way to brush our teeth?
6. What do the seasons indicate?
7. Which part of the body form the torso?
8. What is diet?
9. What does a family provide?
10. With whom do we share our joy and sorrow?

Q III A Give reasons: **10**

1. We should respect our elders.
2. We study the environment.
3. Birds build nests.
4. We need to change types of clothes according to seasons.
5. We should take care of our environment.

B. Answer the following in brief: **15**

1. Describe the features of cottage industry.
2. What is rumination?
3. What is germination?
4. Write in brief about the importance of farming in India?
5. What is the cycle of season?

C. Draw and label the missing phases of the moon : **3**

Full moon	? ?	Half moon
? ?	? ?	New Moon

All the best